Question 1

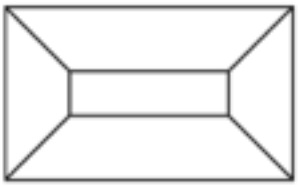

For each of these shapes write down

the number of lines of symmetry

and

the order of rotational symmetry.

The first one is done for you.

Lines of symmetry 2

Rotational symmetry order 2

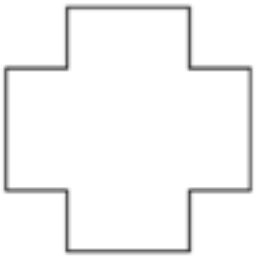

Lines of symmetry _____

Rotational symmetry order _____

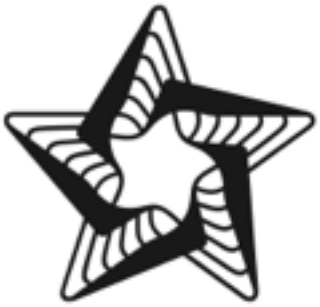

Lines of symmetry _____

Rotational symmetry order _____

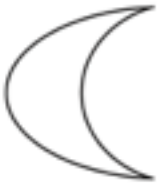

Lines of symmetry _____

Rotational symmetry order _____

[6]

Question 2

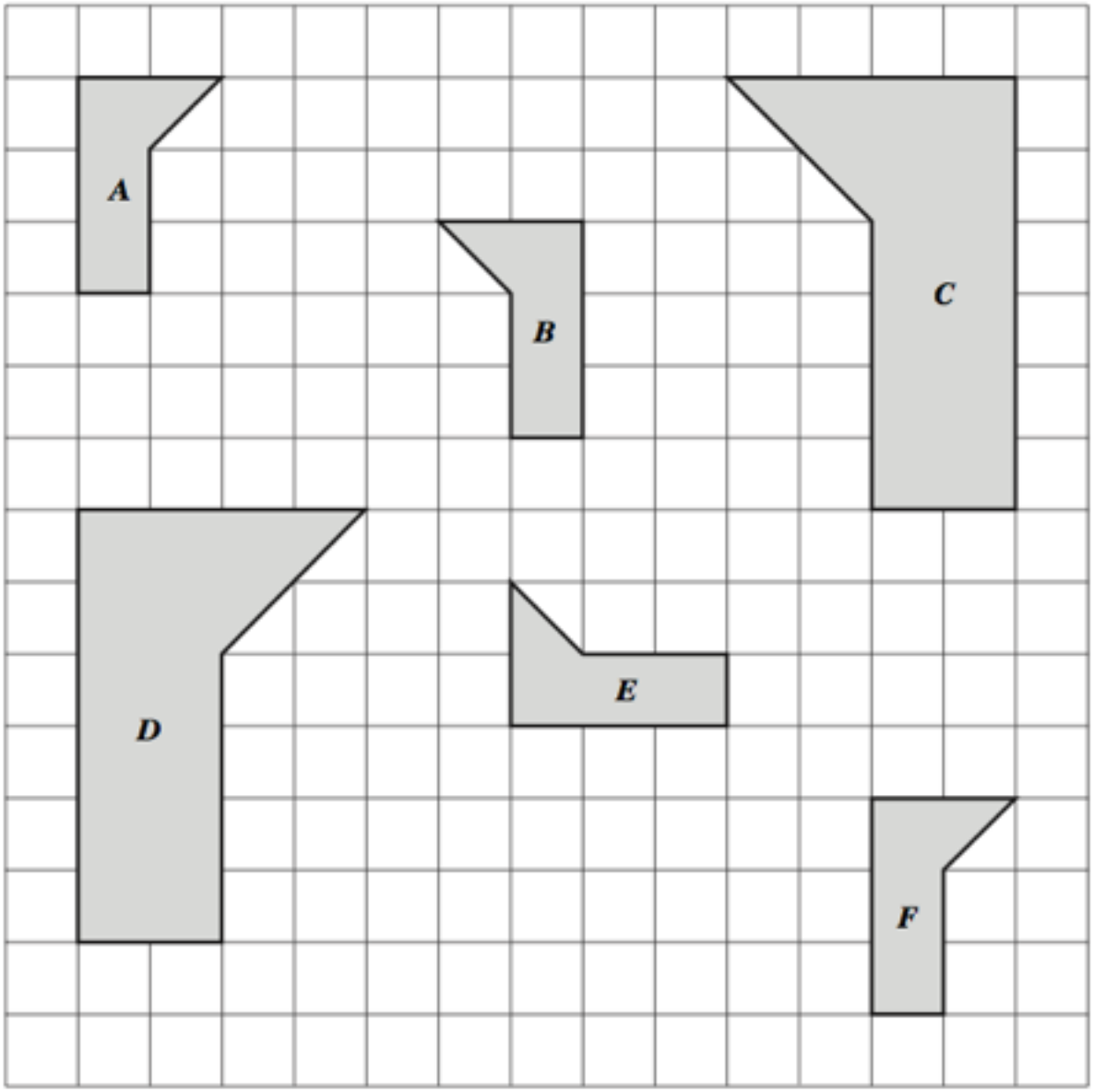

Write down the letters of the shapes which are congruent to shape *A*.

Answer ..... *(2 marks)*