Name: _____

April 25th	5-a-day	Foundation

$0.1 \times \square = 6$

$5 \div \square = 500$

Find the approximate value of

$$\frac{41 \times 197}{78}$$

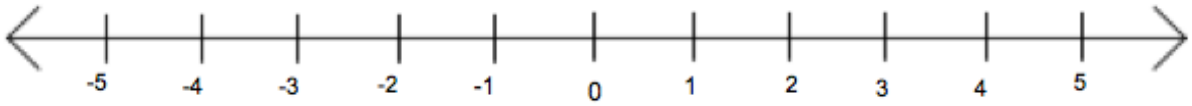

Draw $x \geq 3$ on the number line

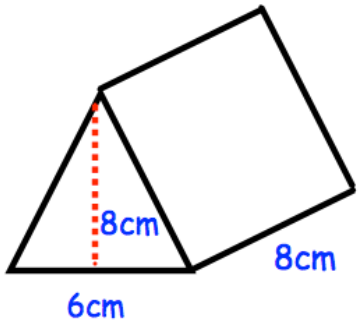

Calculate the volume of this prism.

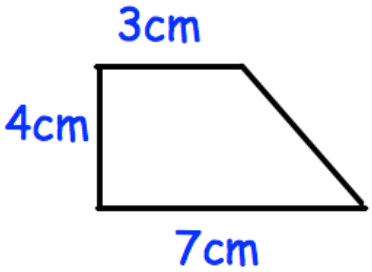

Calculate the area