Name: _____

April 13th	5-a-day	Foundation

$$\frac{3}{5} \div \frac{7}{8}$$

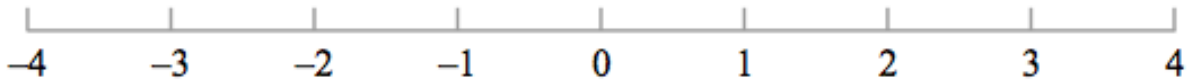

Draw a line to represent $x \geq 2$

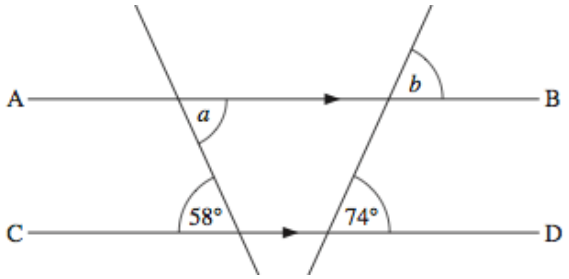

a =

b =

Give a reason for your answer for a

Give a reason for your answer for b

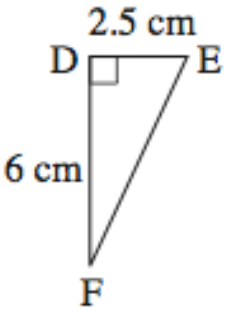

Calculate the length of EF