Name: _____

August 1	**5-a-day**	**Foundation**

Calculate the volume

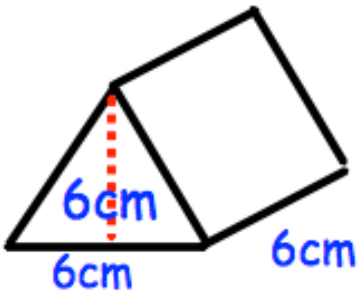

$a = y + 4$ Make y the subject

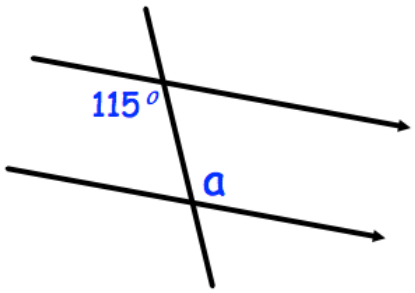

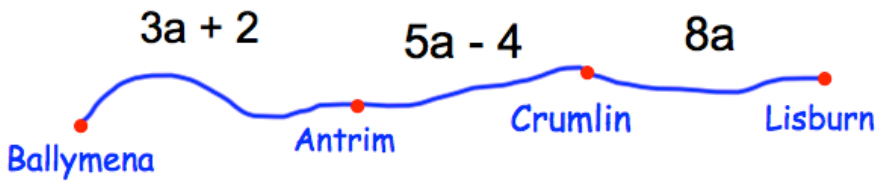

Size of a?

Reason?

Write an expression for the distance from Ballymena to Lisburn

Barry adds together two consecutive integers.

Is his answer always even, always odd or could be either?