Name: _____

December 24	**5-a-day**	**Foundation**
Solve $5(y + 3) = 100$		Solve $3w + 3 = w + 10$
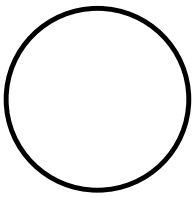 Draw and label a diameter		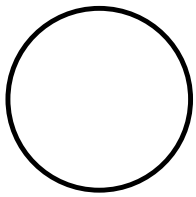 Draw and label a segment
There are 200 cars in a car park. 40 of the cars are blue. Write the relative frequency of a blue car		The relative frequency of a red car is 0.3. How many red cars are there?
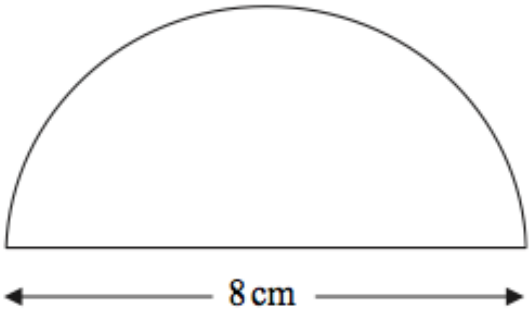 		Calculate the area
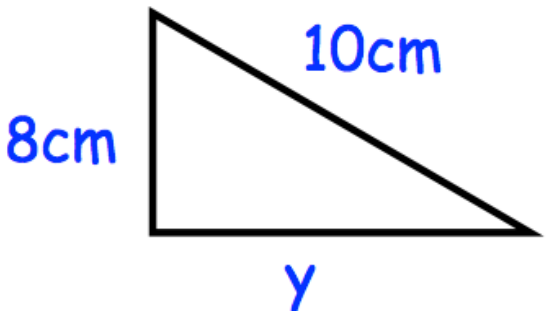 		Calculate y