Name: _____

January 26	**5-a-day**	**Foundation**

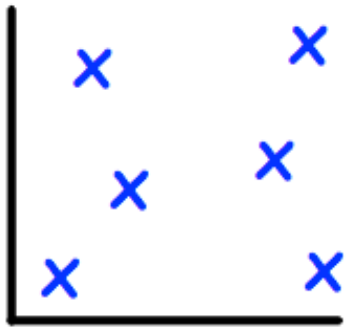

What type of correlation is shown?

Factorise

$y^2 + 7y$

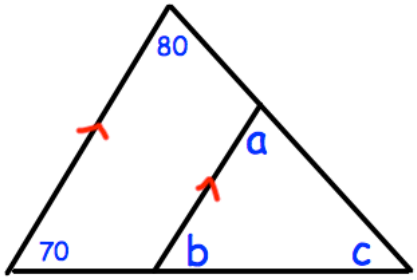

Find the size of a, b and c

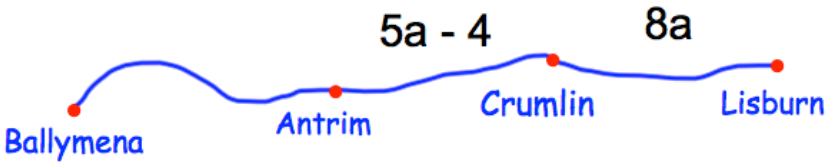

The distance from Ballymena to Lisburn is 20a.
What is the distance from Ballymena to Antrim?

Expand and simplify

$(y + 2)(y + 5)$