Name: _____

July 2	**5-a-day**	**Foundation**

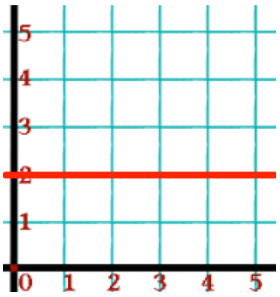

What is the equation of this line?

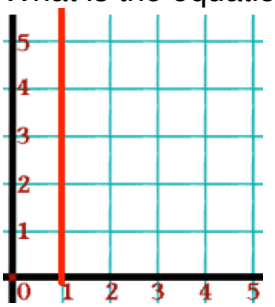

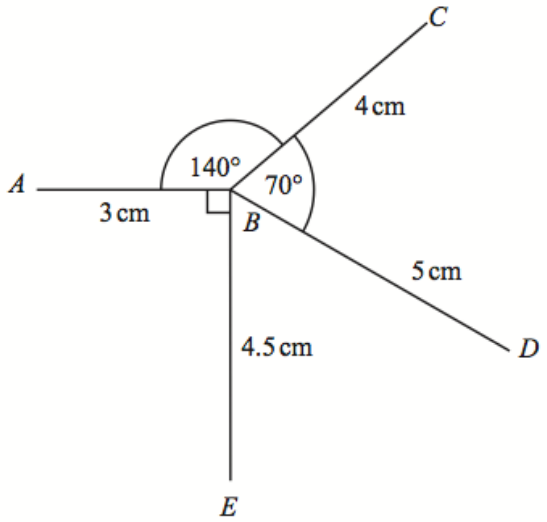

What is the equation of this line?

What length is the line BD?

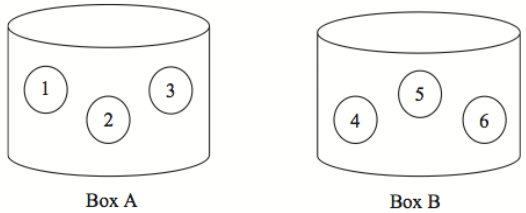

Mark with the letter P, the two lines that are perpendicular.

A counter is picked at random from each box.

List all the possible outcomes.

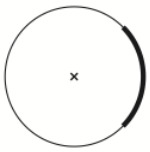

Name the part of the circle shown.

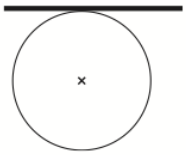

Name the part of the circle shown.