Name: _____

July 4	**5-a-day**	**Foundation**
Solve 7x + 13 = 9x + 1		
The diameter of a circle is 5.5cm. Calculate the circumference of a circle to 1 decimal place.		
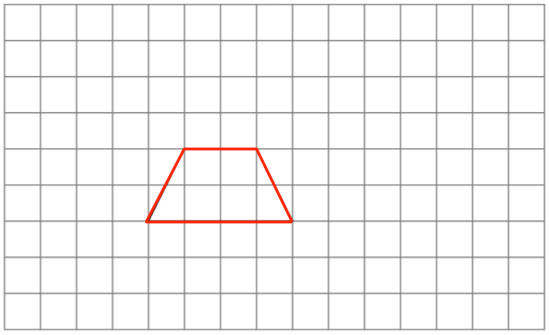 Show how the trapezium can tessellate.		
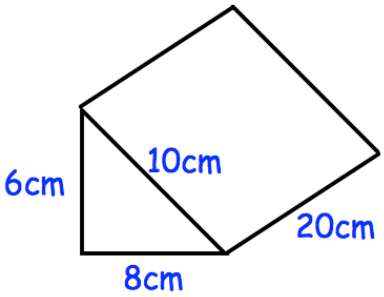	Calculate the surface area	
Is this triangle right-angled?	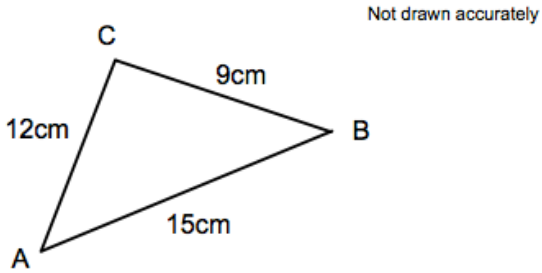	