Name: _____

July 9	**5-a-day**	**Foundation**
Find the nth term 2, 5, 8, 11, ...		Work out the 100th term
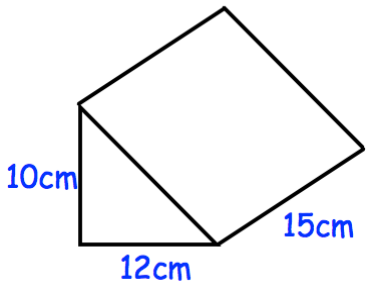		Calculate the volume
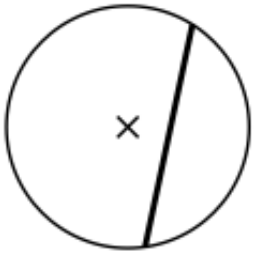		What part of the circle is shown?
$\frac{2}{3}$ or $\frac{3}{5}$		Which is smaller? Show your method
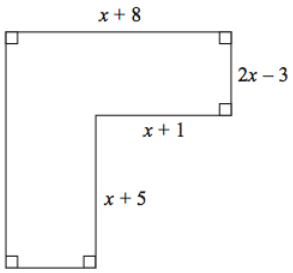		Write an expression for the perimeter of the shape.