Name: _____

June 20	**5-a-day**	**Foundation**
The nth term of a sequence is 20 - 5n Work out the first 5 terms		
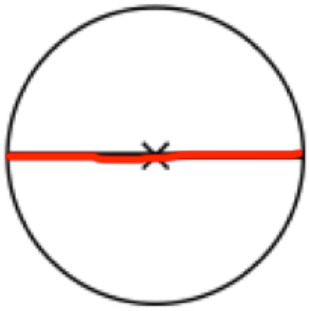	What part of the circle is shown? (in red)	
Find the lowest common multiple of 5 and 12		
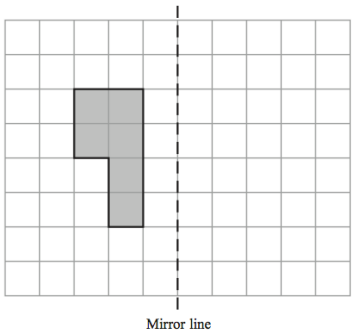	Reflect the shape in the mirror line.	
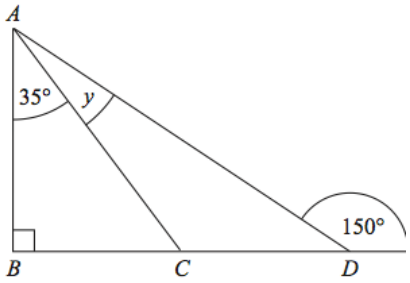	Calculate y	