Name: _____

June 22	5-a-day	Foundation

Write 50 as a product of primes, in index form.

Calculate the area of the shape.

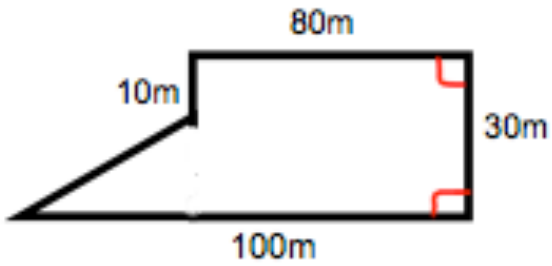

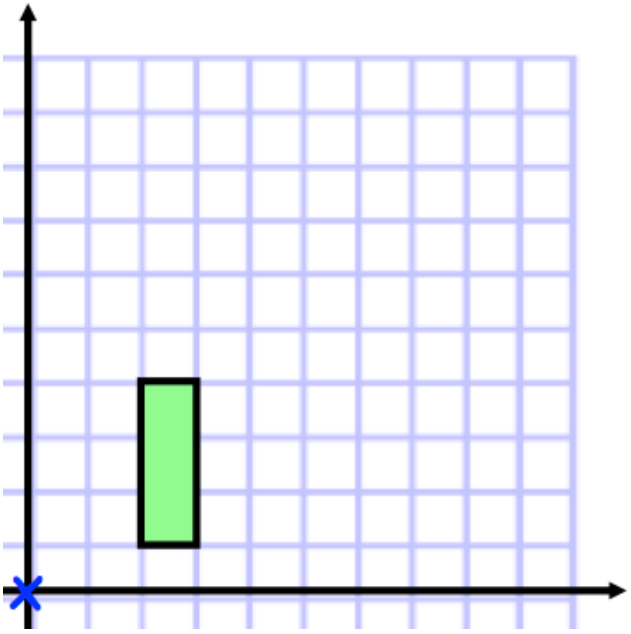

Enlarge the rectangle, by scale factor 2 from the centre of enlargement (0,0)

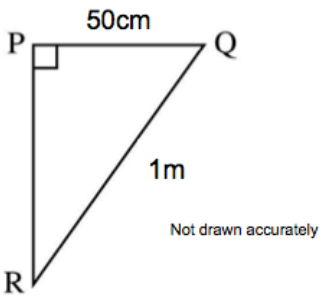

Calculate the length of PR