Name: _____

June 5	**5-a-day**	**Foundation**

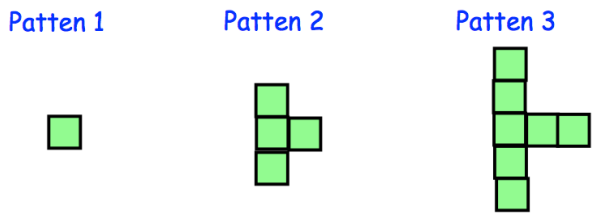

Draw Pattern 4

How many squares are in pattern 5?

What is the nth term for the number of squares?

Write 20 as a product of primes.

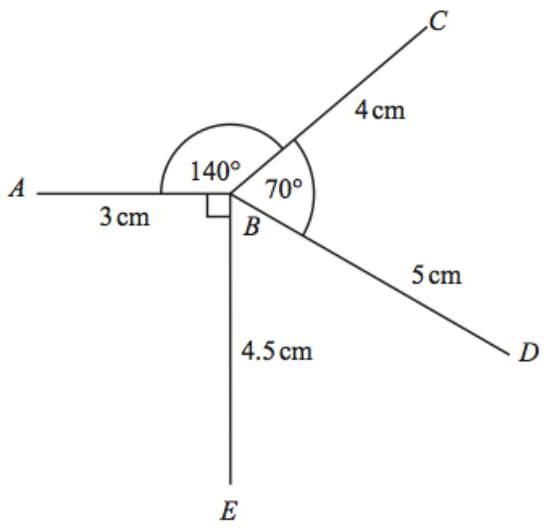

What length is the line BE?

Work out the size of angle DBE.