Name: _____

May 14th	**5-a-day**	**Foundation**
Make w the subject of $w + y = a$		
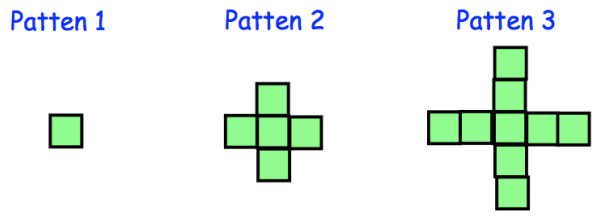		Draw Pattern 4 below
How many squares will be in pattern 6?		Write an expression for the number of squares in pattern n
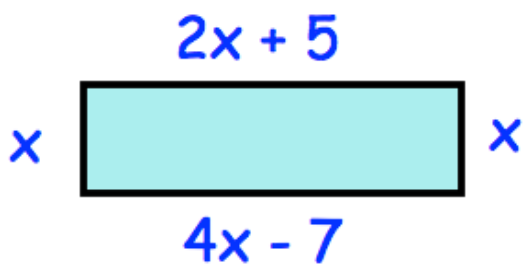		Find the value of x.
Find the perimeter of the rectangle		