Name: _____

| **May 6th** | **5-a-day** | **Foundation** |
|---|---|---|
| 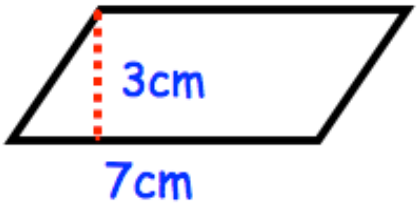 <br>Calculate the area of this parallelogram | | |
| 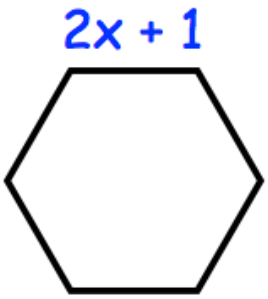 | Write an expression for the perimeter of this regular hexagon. | |
| 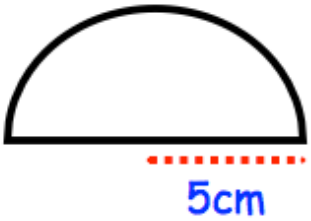 <br>Calculate the area | | |
| $2\frac{2}{3} + 1\frac{1}{5}$ | | |
| The weight of a seal was 4kg in January.<br><br>In February the weight of the seal was 5kg. | What is the percentage increase? | |