Name: _____

November 6	**5-a-day**	**Foundation**

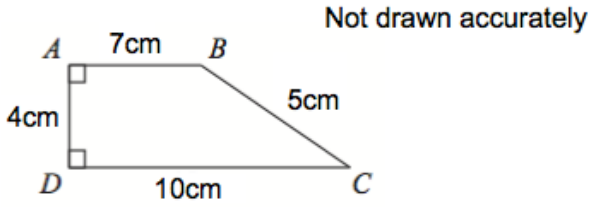

Calculate the area

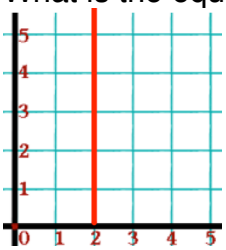

What is the equation of the line?

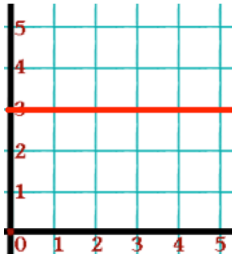

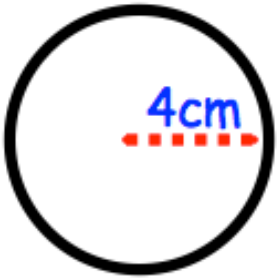

What is the equation of the line?

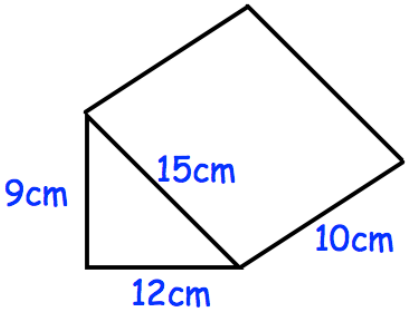

Work out the area.
Leave your answer in terms of pi.

Calculate the volume.

Hollie has £900 that she wants to exchange into Euro.

The exchange rate is £1 = €1.44

The lowest note that the post office has is €20.

How many Euro can Hollie buy and how much will this cost her?