Name: _____

November 7	5-a-day	Foundation

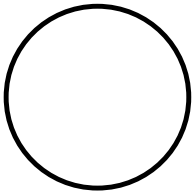

Draw a sector

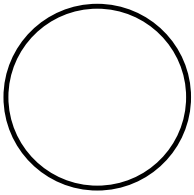

Draw a tangent

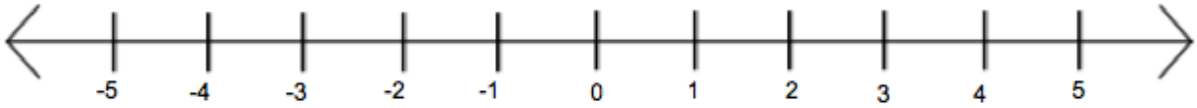

Draw $x \leq -2$ on the number line.

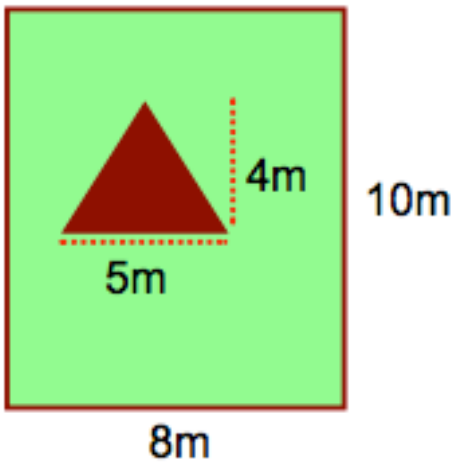

The picture shows a triangular flowerbed in a lawn.

Calculate the area of the flowerbed.

What percentage of the garden is grass?

$$4\frac{1}{2} + 2\frac{2}{3}$$