Name: _____

October 22	5-a-day	Foundation

$$\frac{2}{5} \div \frac{2}{3}$$

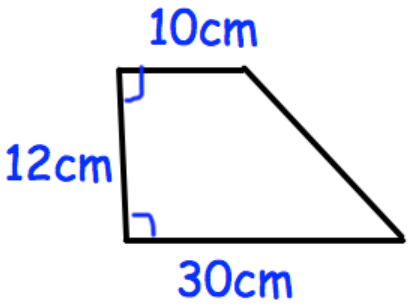

Find the area

Write as a single number in index form

$$3^3 \times 3^2 \times 3^4$$

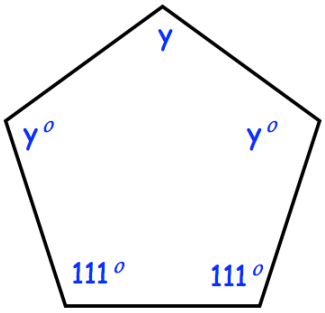

Find y

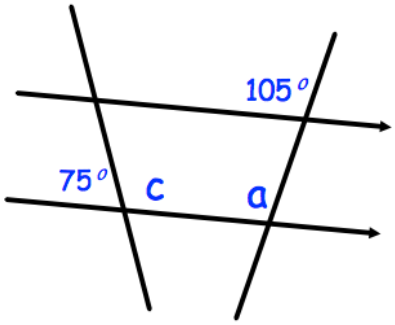

Size of a?

Size of c?