Name: _____

September 7	**5-a-day**	**Foundation**

Work out 12% of £500

Decrease 60 by 5%

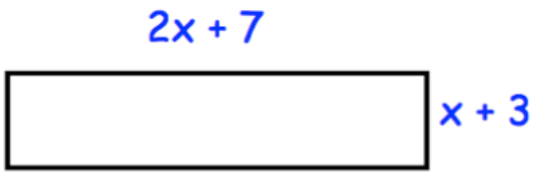

The perimeter is 50cm.

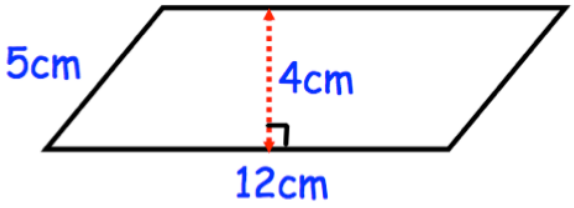

Find x

Calculate the area of the parallelogram.

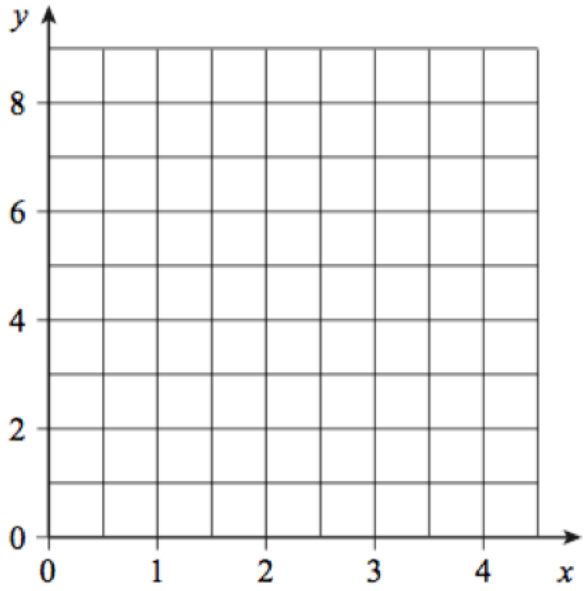

On the grid, draw the graph of x = 4

On the grid, draw the graph of
x + y = 6