Name: _____

April 11	**5-a-day**	**Higher**
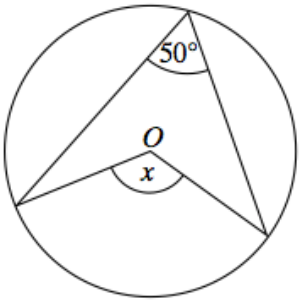	Work out x	
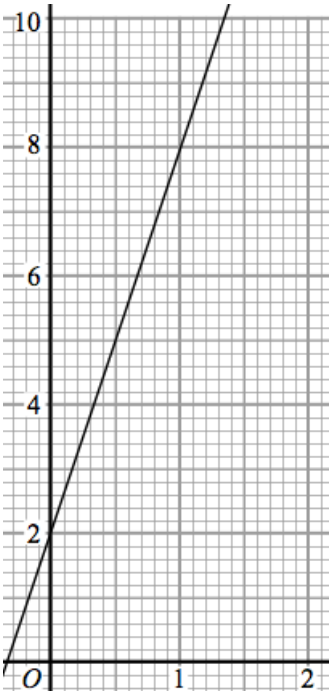	What is the equation of the line? A line is perpendicular to the one shown and passes through (0, 4). What is it's equation?	
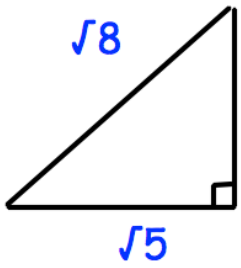	Calculate the length of the missing side. Leave your answer as a surd.	
Convert 0.54242424242.... into a fraction		