Name: _____

April 22	**5-a-day**	**Higher**
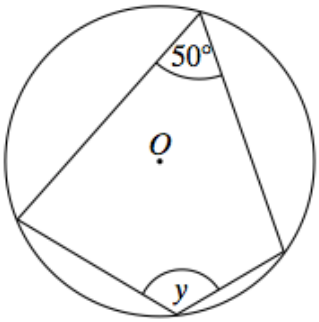	Find y	
Simplify √200		
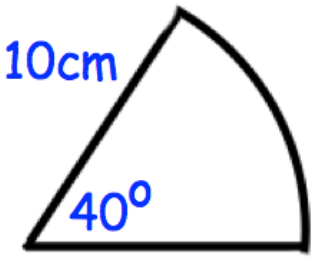	Calculate the perimeter.	
Expand and simplify $(3 + \sqrt{7})^2$		
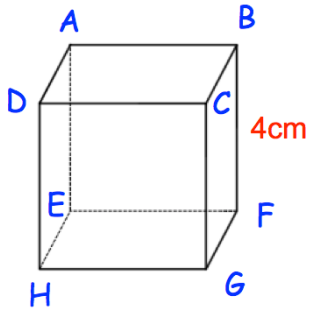	Shown is a cube. Find angle AGE	