Name: _____

April 23	5-a-day	Higher

Write down the value of:

$27^{2/3}$

Write down the value of:

8^{-2}

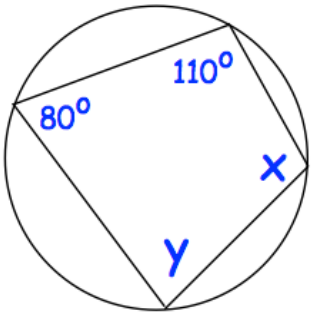

x =

y =

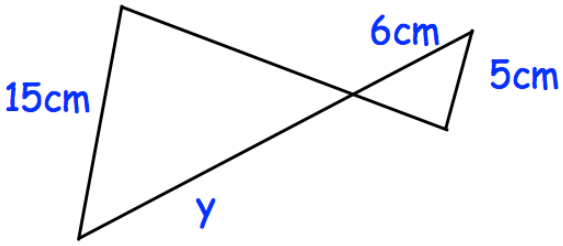

Find y

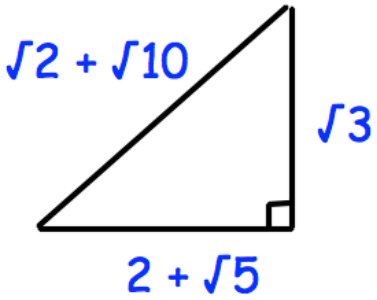

Prove this triangle is right-angled.