Name: _____

April 6	**5-a-day**	**Higher**
What is the size of each exterior angle of a regular 12 sided polygon?		
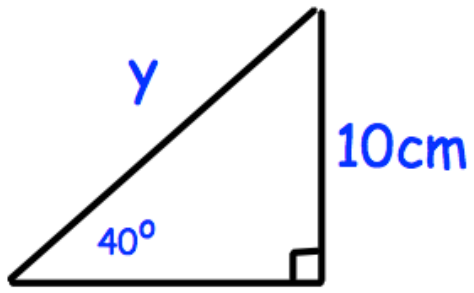	Find y	
y is directly proportional to the cube root of x. When y = 100, x = 125. Find y when x = 27		
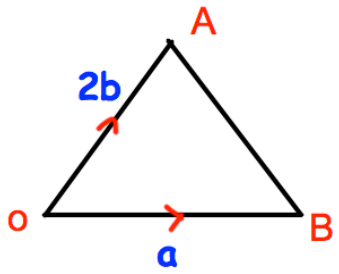	What is the vector BA?	
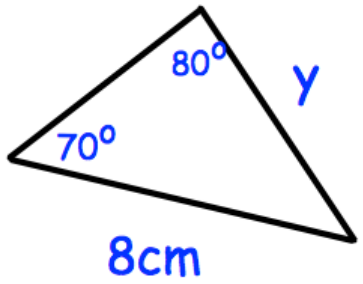	Calculate y	