Name: _____

August 1	**5-a-day** **Higher**
Factorise $x^2 - 14x + 48$	Factorise $x^2 + 17x + 60$
Express $\sqrt{32}$ in its simplest form.	
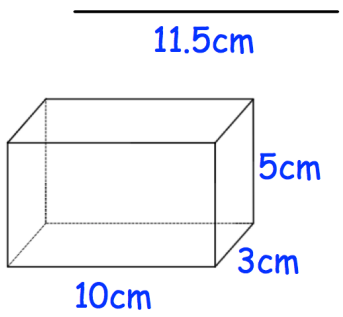	Is it possible to fit a thin, straight rod that is 11.5cm entirely inside the box?
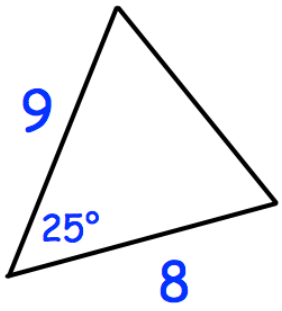	Find the area of the triangle.
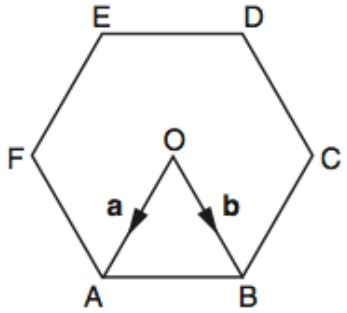	Find in terms of **a** and **b** **BA** **AE**