Name: _____

August 25	**5-a-day** **Higher**
Write 50 as a product of primes.	
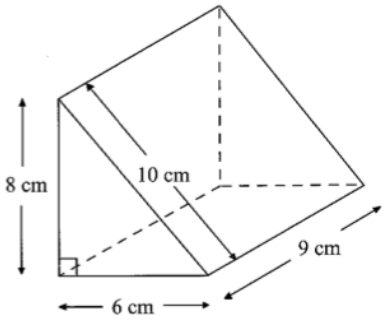	Calculate the volume.
Factorise $x^2 - y^2$	Factorise $2x^2 + 17x + 21$
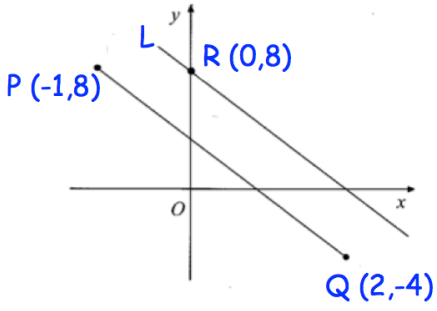	Line L and PQ are parallel. Find the equation of L.
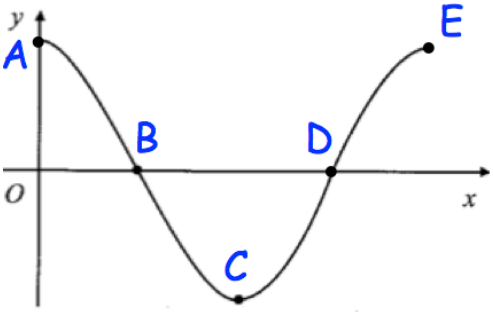	Shown is the graph of (circle the correct answer) y = cos x° y = sin x° y = tan x° Write down the coordinates of A.