Name: _____

December 10	**5-a-day**	**Higher**
Simplify $\frac{7^2 \times 7^3}{7}$		
Find the midpoint of (-2, 2) and (4, 9) 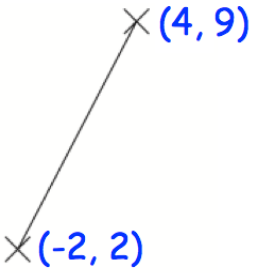		
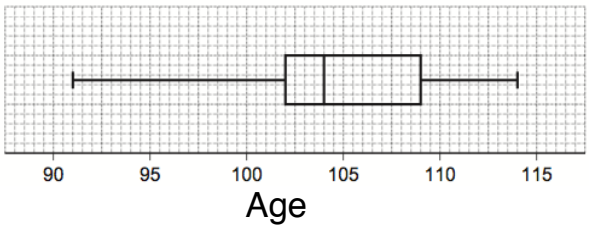	What is the range? What is the interquartile range?	
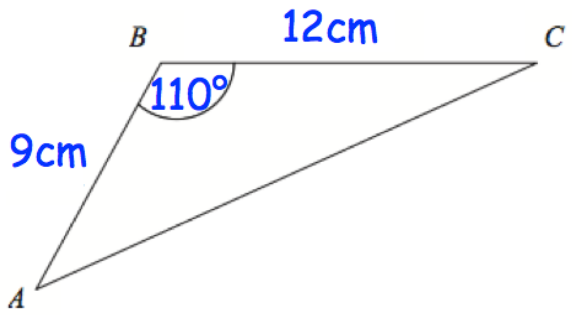	Find AC.	
$x^2 - 8x + 10 = (x - p)^2 + q$ Find the value of p and q.		