Name: _____

December 16	5-a-day	Higher
Make w the subject of the formula $a = 3w + 7$		
Express $\sqrt{32}$ in its simplest form.		
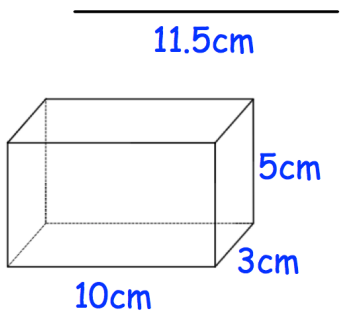	Is it possible to fit a thin, straight rod that is 11.5cm entirely inside the box?	
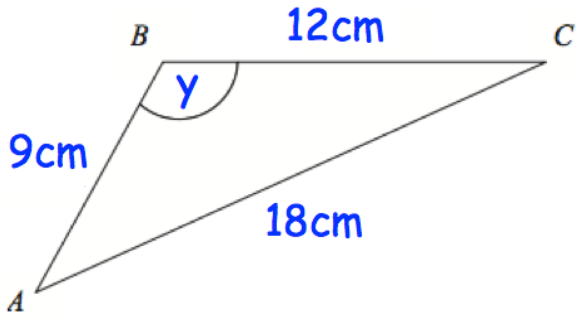	Find y.	
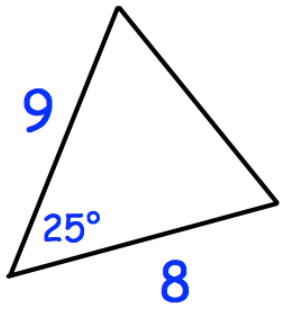	Find the area of the triangle.	