Name: _____

January 18	**5-a-day**	**Higher**

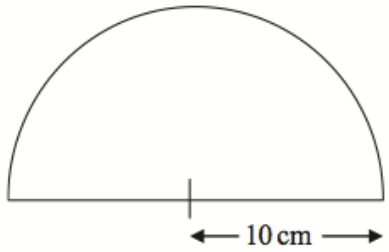

Calculate the perimeter of:

Factorise

$y^2 - 100$

Simplify

$(2xy^3)^3$

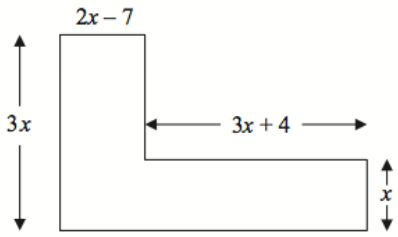

Find an expression for the area.

Calculate the volume of the tetrahedron

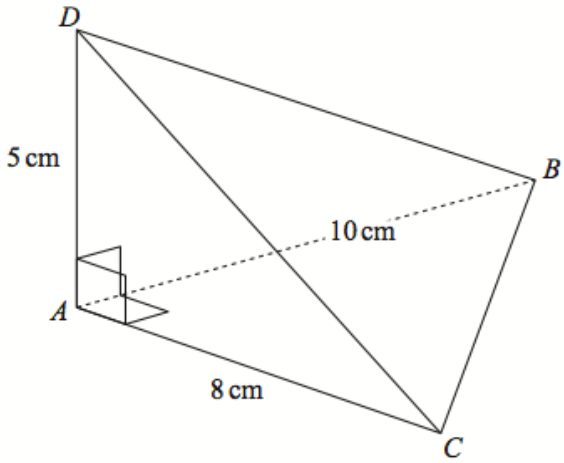

Calculate angle ABD

AB = 10cm
AC = 8cm
AD = 5cm