Name: _____

January 3	**5-a-day**	**Higher**
A field is 3 metres longer than wide. The width of the field is x metres. The area of the field is 10m²		Find x.
Shown is a right angled triangle. 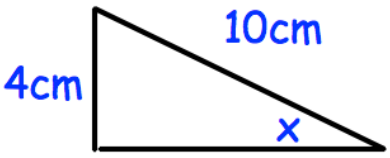 Find angle x.		
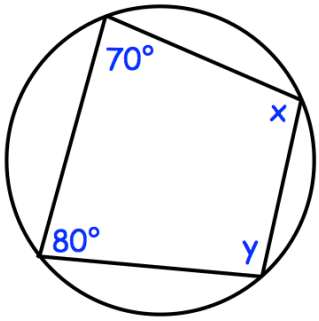 		Find x and y
Shown is f(x) 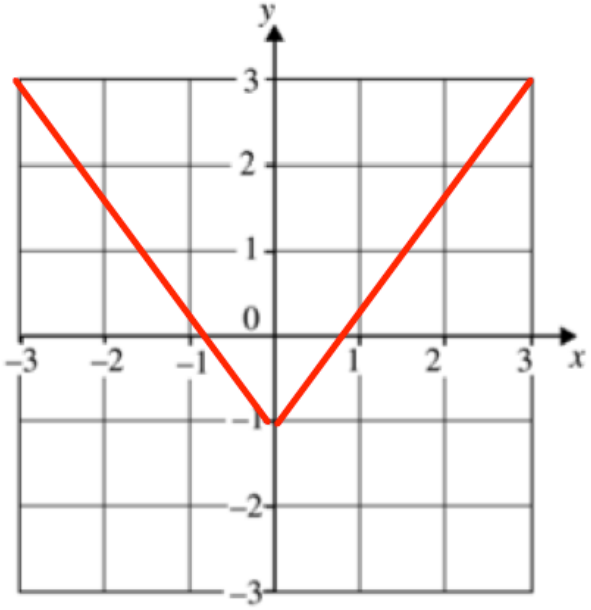 		Sketch the function f(x + 1) 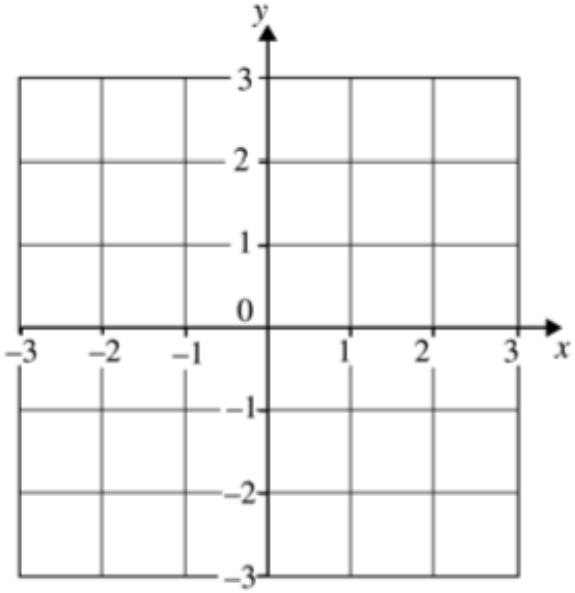