Name: _____

July 12	**5-a-day**	**Higher**

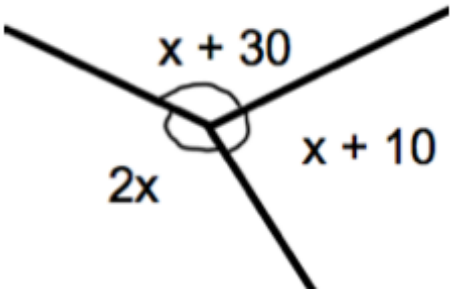

Find the size of each angle.

Factorise fully.

$36a^2 - 4y^2$

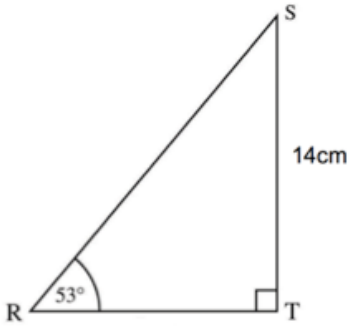

Find the length of RS.

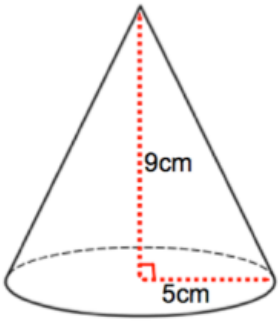

A cube has the same volume as the cone shown.
Find the side length of the cube.

Simplify

$\sqrt{200}$

Work out

$\sqrt{200} + \sqrt{50}$