Name: _____

June 29	**5-a-day**	**Higher**

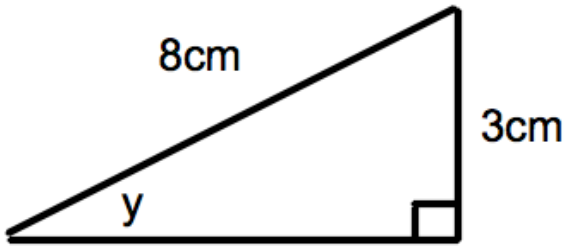

Calculate angle y

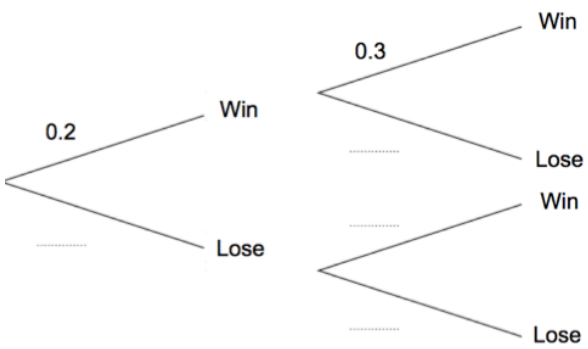

Solve

$3(x + 8) = x + 6$

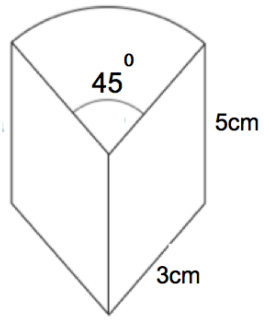

Complete the tree diagram.

What is the probability of 2 losses?

What is the probability of exactly one win?

Calculate the surface area.