Name: _____

May 12	**5-a-day**	**Higher**
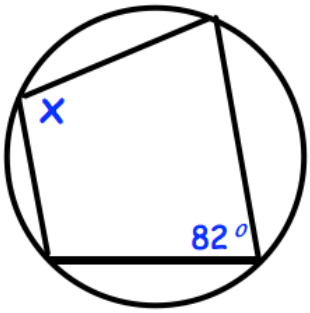	Calculate angle x	
Find the perimeter	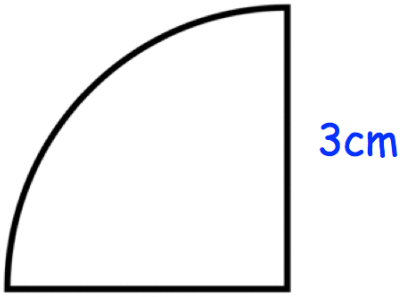	
A bag contains 7 sweets. 4 are strawberry 3 are lemon James picks 3 at random.	What is the probability all 3 are the same flavour?	
Convert 0.515515515... into a fraction		
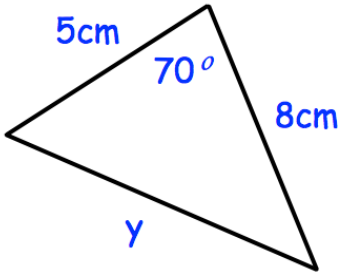	Calculate y.	