Name: _____

May 16	**5-a-day**	**Higher**
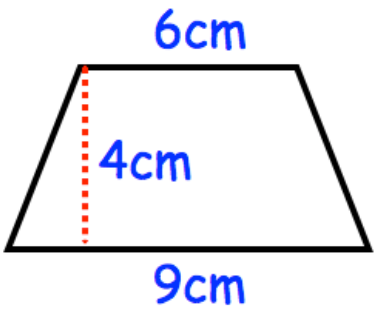	Calculate the area	
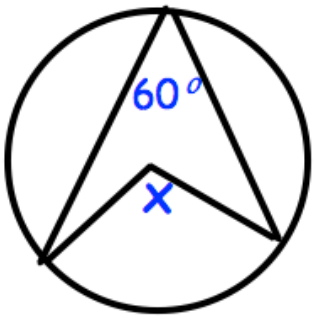	Calculate angle x	
Simplify $8\sqrt{15} \div 2\sqrt{5}$		
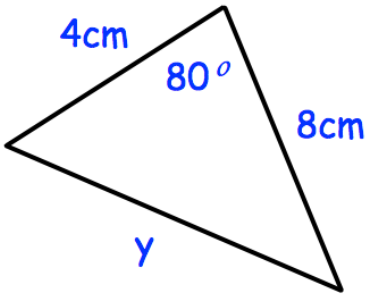	Calculate y.	
Simplify $\dfrac{x^2 - 1}{x^2 + 4x + 3}$		