Name: _____

May 25	**5-a-day**	**Higher**
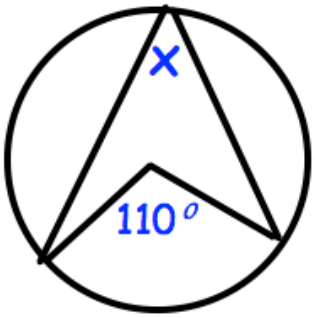	Calculate angle x	
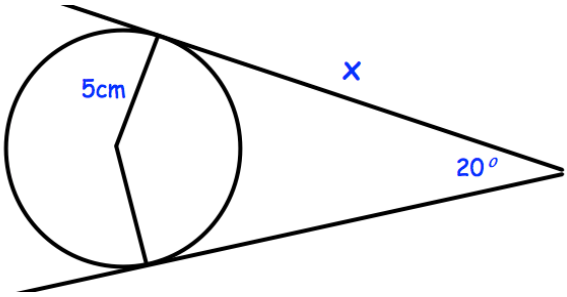	Calculate the length of x.	
Solve $5x^2 - 11x + 2 = 0$		
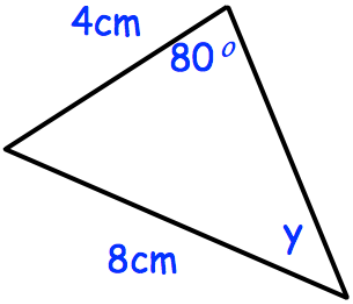	Calculate y	
Simplify $\frac{x}{x+3} \times \frac{3}{2x}$		