Name: _____

October 23	**5-a-day** **Higher**
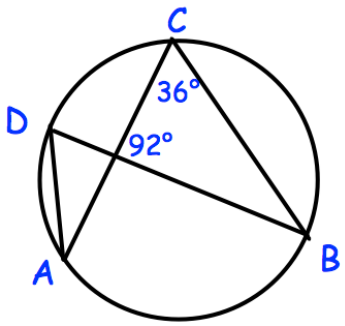	Find the size of angles: CBD ADB
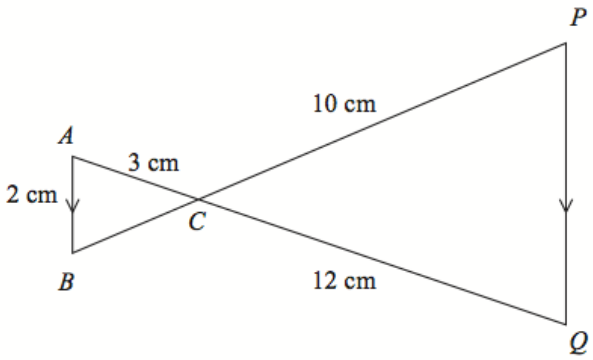	Find PQ
	Find BC.
Calculate the distance between (9, 5) and (2, –19)	
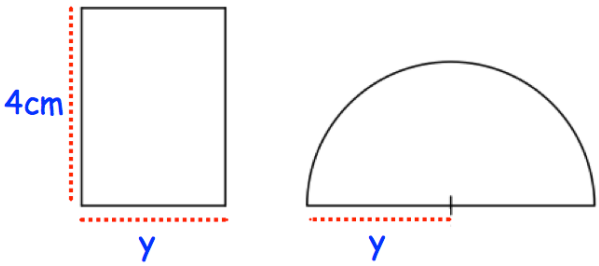	The perimeters are equal. Find y.