Name: _____

October 28	**5-a-day** **Higher**
Factorise $x^2 + 2x - 15$	Factorise $x^2 - 8x - 9$
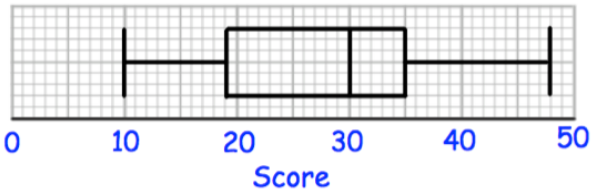	Find the range. Write down the median.
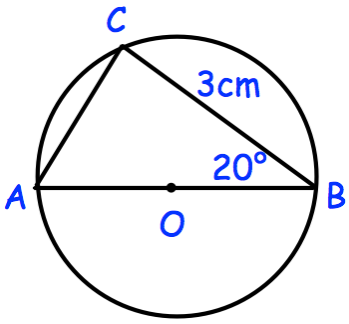	Find the size of the diameter, AB.
Calculate the area of the major sector. The minor sector has angle 110 degrees.	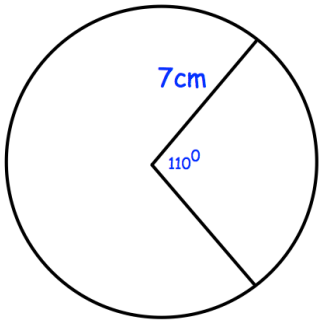
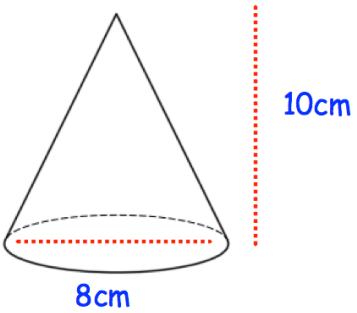	Calculate the volume of the cone.