Name: _____

| **September 15** | **5-a-day** **Higher** |
|---|---|
| 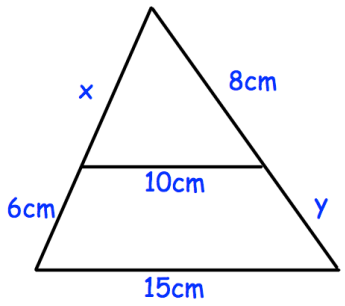 | Find x and y. |
| Factorise $x^2 + 2x - 8$ | Factorise $x^2 - 81$ |
| 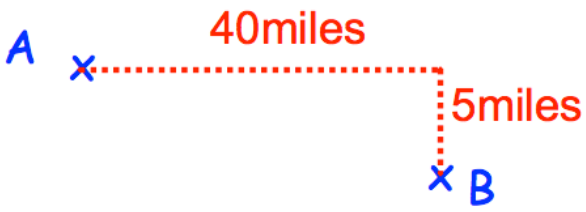 <br>Calculate bearing of B from A. | |
| A is directly proportional to the cube root of B.<br><br>When A = 90, B = 27.<br><br>Find A in terms of B. | |
| 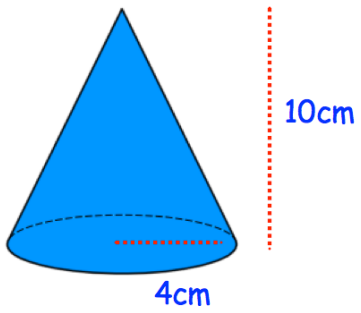 | Calculate the volume of the cone. |