Name: _____

September 22	**5-a-day** **Higher**
Solve 5x + 2 < 7	Represent the answer on the number line 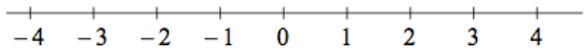
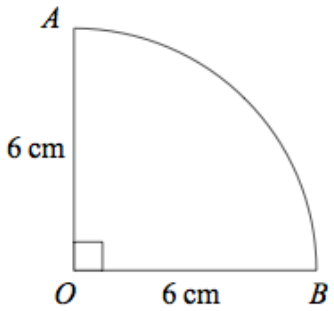 	Calculate the perimeter of this sector.
Shown is a right angled triangle 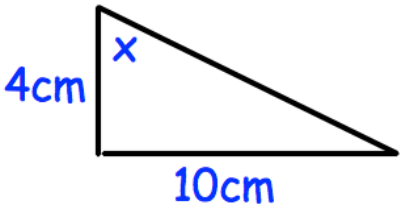 Find x	
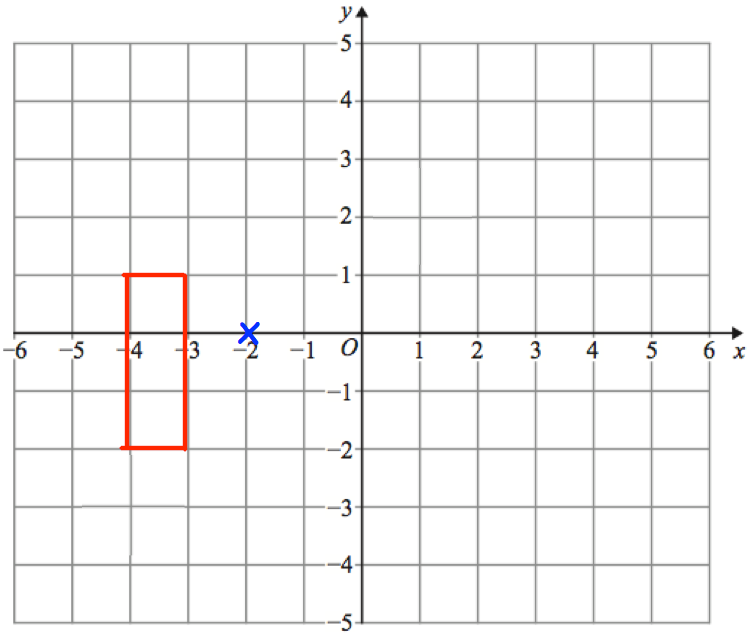 Enlarge the rectangle by scale factor -2, centre of enlargement (-2, 0)	