Name: _____

January 2nd	**5-a-day**	**Foundation**
$\frac{3}{4} - \frac{1}{3}$		$\frac{3}{4} + \frac{4}{7}$
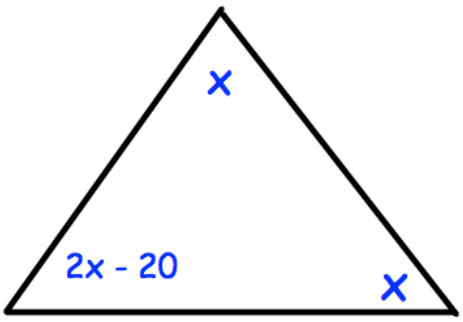		Find the value of x
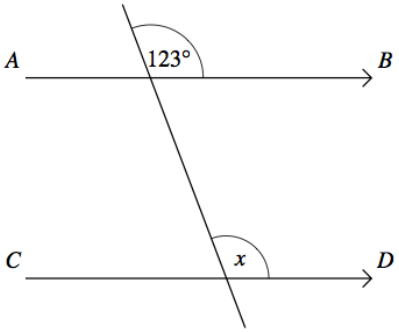		What size is angle x? Give a reason for your answer
n is an integer $14 < 3n \leqslant 21$ Write down all the solutions		
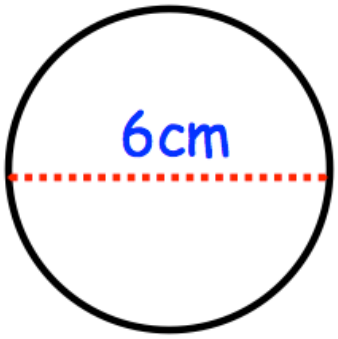		Calculate the circumference of this circle