Name: _____

| **January 4th** | **5-a-day** | **Numeracy** |
|---|---|---|
| Work out 93 subtract 35 | | |
| 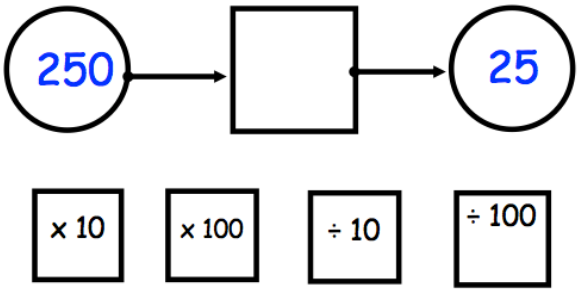  | | |
| Work out 8 squared. | | |
| Work out 1.8 add 4.3 | | |
| 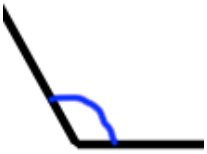 Type of angle: _____ | 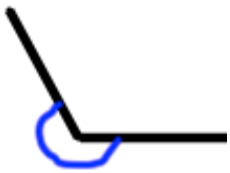 Type of angle: _____ | |