Name: _____

March 16th	**5-a-day**	**Foundation**
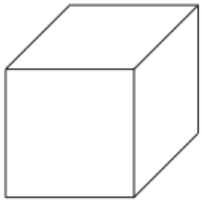 A cube has side length 5cm.		Calculate the surface area
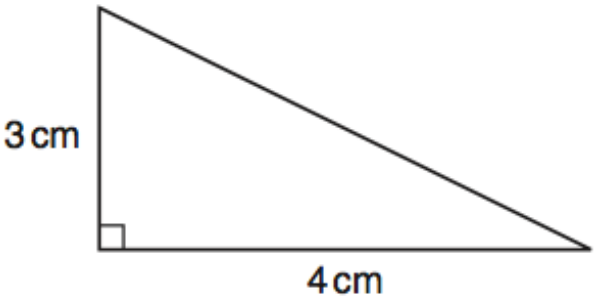		Calculate the area of this triangle
Calculate the length of the diagonal		
Draw a stem and leaf diagram 28 38 19 33 32 37 41 27 45 23 44 38		
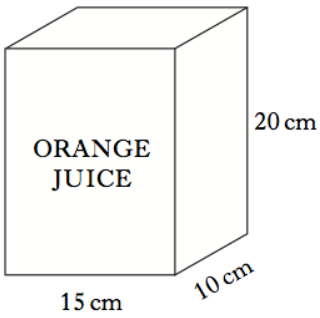		A glass holds 120cm³ How many glasses can be filled?