Name: _____

March 21st	**5-a-day**	**Foundation**

This is the an approximate to convert Fahrenheit to Celius

$$C = \frac{F - 30}{2}$$

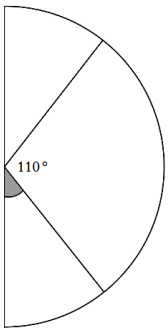

Convert 40^0F into ^{0}C

This shape is made from one large piece and two identical smaller pieces.

Find the shaded angle.

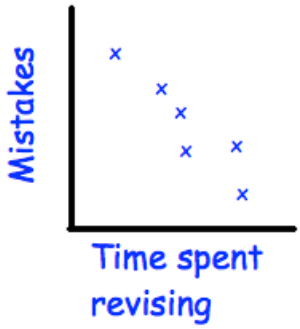

Describe the relationship shown

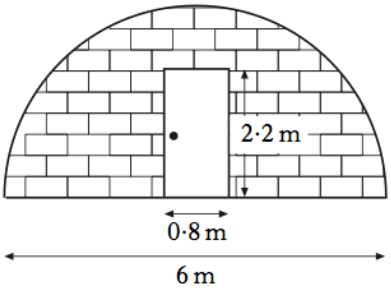

Calculate the area of bricks