Name: _____

December 3rd	**5-a-day**	**Numeracy**
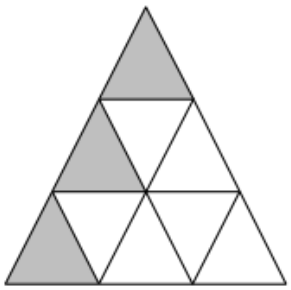	What fraction of this shape is shaded?	
How many grams are in 4.5 kilograms?		
342 ÷ 6	253 x 5	
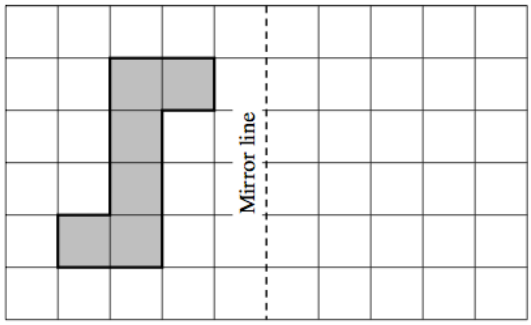	Reflect the shape in the mirror line.	
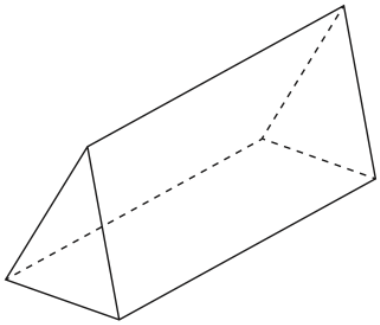	Write down (a) the number of edges (b) the number of faces	