Name: _____

November 12th	**5-a-day**	**Numeracy**
What is the mathematical name of this solid?	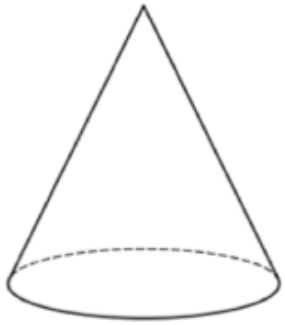	
Simplify a + a + a	Simplify a x a x a	
Find y. 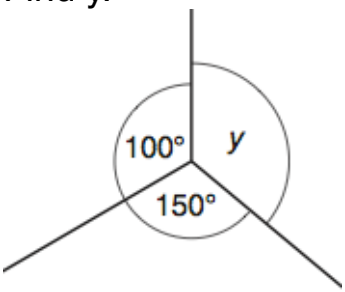 		
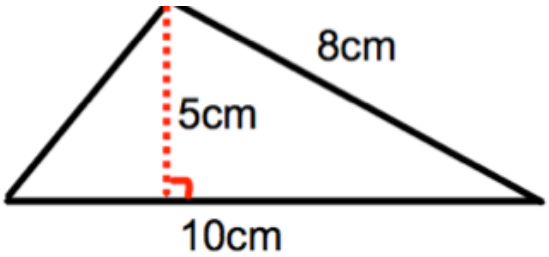 	Find the area of the triangle.	
Nick works out the mean of three numbers. The mean is 6. Write down three numbers with a mean of 6.		