Name: _____

November 2nd	5-a-day	Numeracy
$-5 + 6$	$-20 \div 4$	
Find y	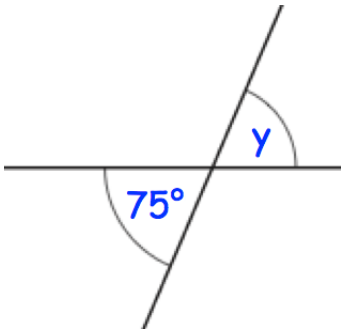	
Find x	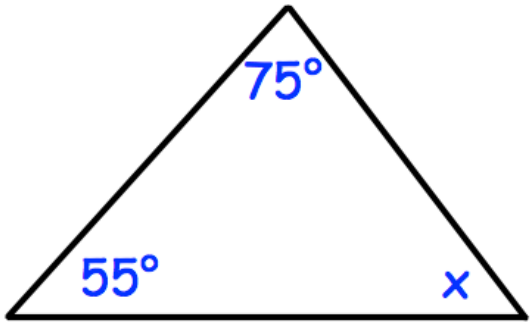	
Find the area of the triangle. 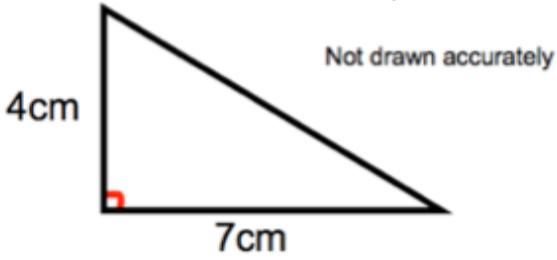		
James saves money every week. Week 1 he saves 1p Week 2 he saves 2p Week 3 he saves 4p Week 4 he saves 8p and so on.	How much money does he have saved in total up to and including week 8.	