Name: _____

November 30th	**5-a-day**	**Numeracy**
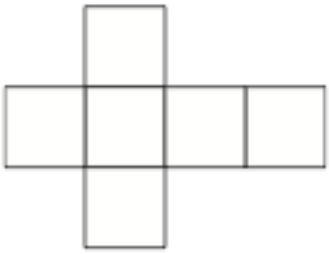	Shown is a net for which solid shape?	
31 x 13	935 ÷ 5	
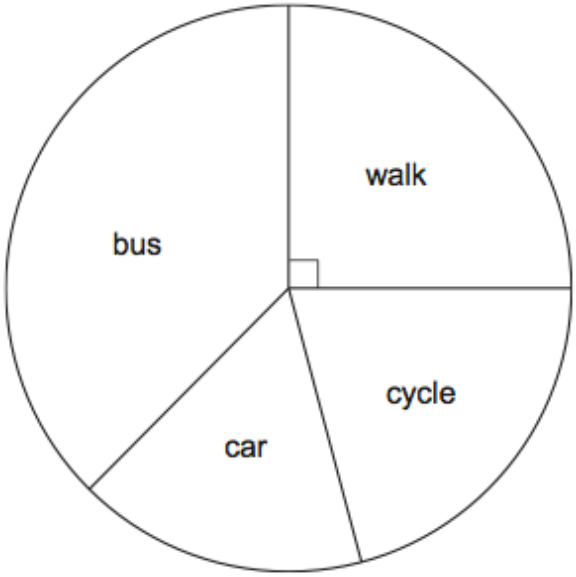	What is the least popular way for students to travel to school?	
	50 students walk to school. How many students go to the school in total?	
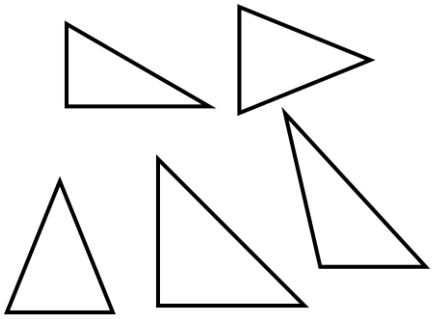	Tick the triangles that are congruent.	