Name: _____

| **September 10th** | **5-a-day** | **Numeracy** |
|---|---|---|
| How many seconds are in 3 minutes? | | How many minutes are in 5 hours? |
| 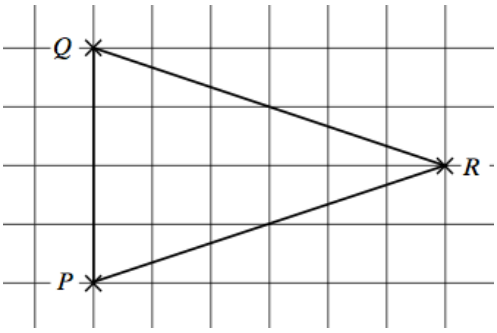 | | What type of triangle is PQR? |
| $2^3$ | | |
| 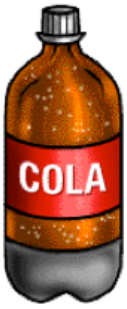 | | This bottle holds 2 litres.<br><br>What is 2 litres in millilitres? |
| 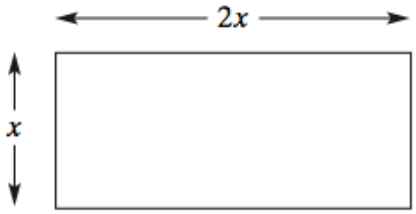 | | Write an expression for the perimeter of the rectangle. |