Name: _____

February 22nd	**5-a-day**	**Numeracy**
Add together 81 and 23		
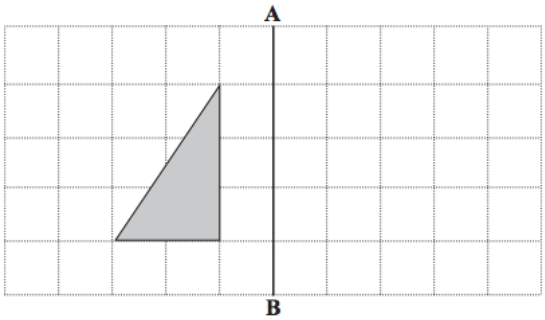	Reflect the triangle in the line AB	
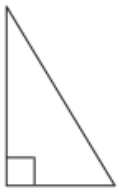 What is the name of this type of triangle?	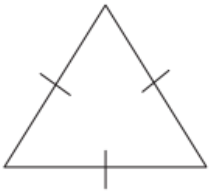 What is the name of this type of triangle?	
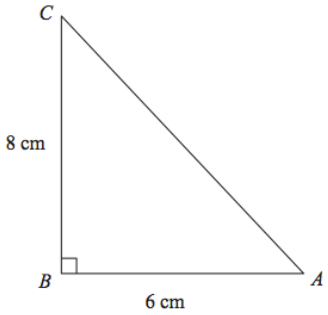	Work out the area of this triangle	
Write these numbers in order, from smallest to largest. 22% $\frac{1}{5}$ 0.3		