Name: _____

February 25th	5-a-day	Numeracy

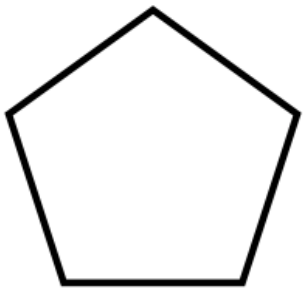

Measure the perimeter of the pentagon

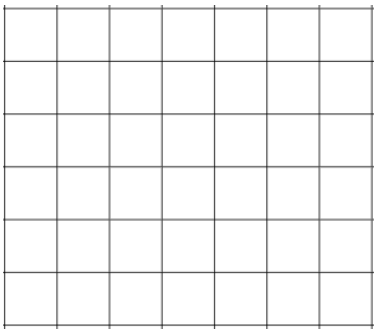

On the centimetre grid, draw a rectangle with area 15cm²

10^2

$5^2 + 4^2$

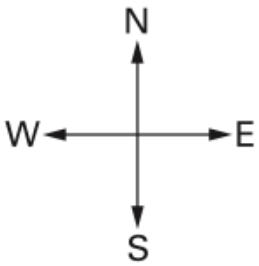

Bob is facing South. He turns clockwise through 90 degrees.

Which direction is he now facing?

638 - 193