Name: _____

January 12th	**5-a-day**	**Numeracy**
Work out 837 add 292		
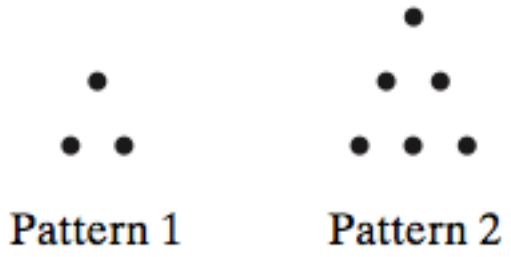		Draw pattern 3
A coach seats 52 people. 250 people want to go on holiday. How many coaches are needed?		How many empty seats will there be?
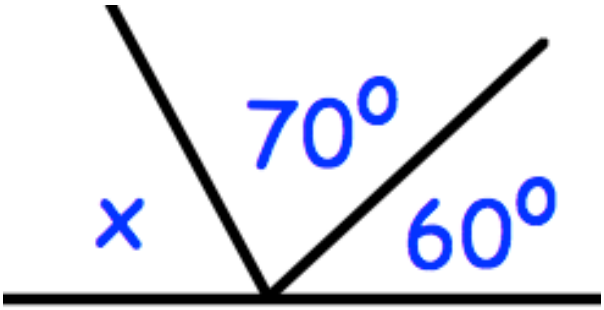		Find x
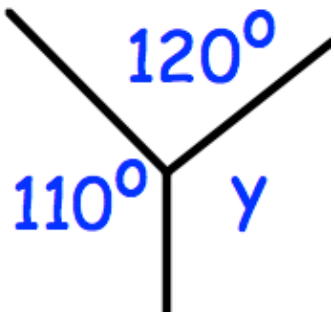		Find y