Name: _____

January 13th	**5-a-day**	**Numeracy**
Work out 13 x 9		
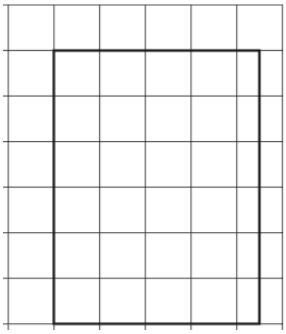	Shown is a rectangle on a centimetre grid. Find the area	
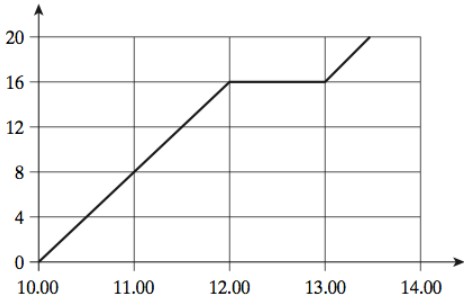	The graph shows the distance from home at each time. How far was Nicky from home at 11:30?	
What happened between 12:00 and 13:00		
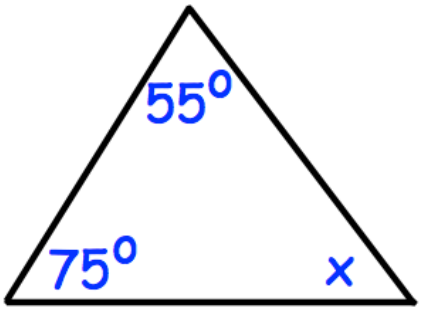	Find x	